#46

Surface Area of Triangular Prisms

Tiers B, C

Exercises

Find the surface area of each triangular prism.

1.

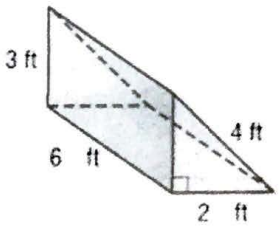

Triangle	Triangle	Face 1	Face 2	Face 3	Sum

Be sure to show your work!

2.

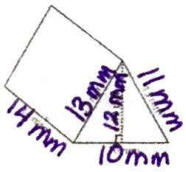

3.

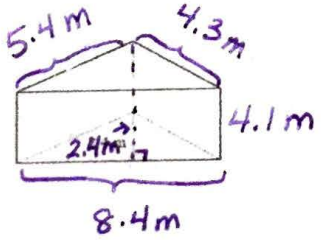

4.

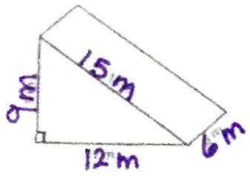

5.

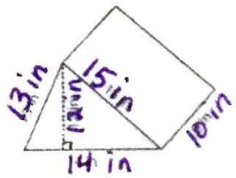