	Name of Polygon Give the best name for each.	Regular or Not?	Formula I would use to solve for area
1) 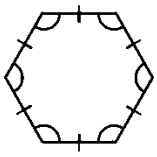			N/A
2) 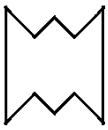			N/A
3) 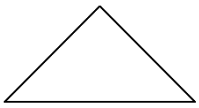			
4) 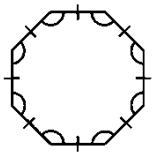			N/A
5) 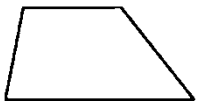			
6) 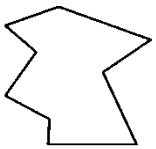			N/A
7) 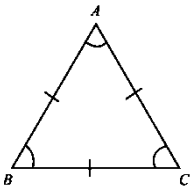			
8) 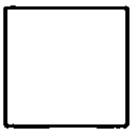			

9) 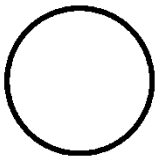			N/A
10) 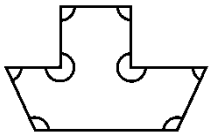			N/A
11) 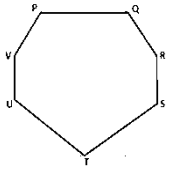			N/A
12) 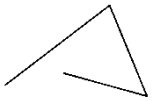			N/A
13) 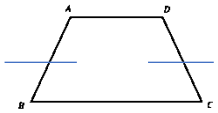			
14) 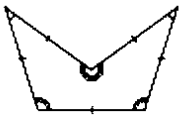			N/A
15) 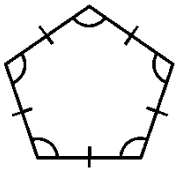			N/A

16) 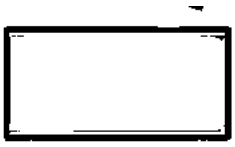			
17) 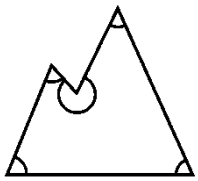			N/A
18) 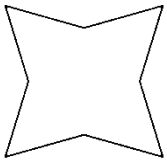			N/A