Name _____

Surface Area and Volume Practice

1)

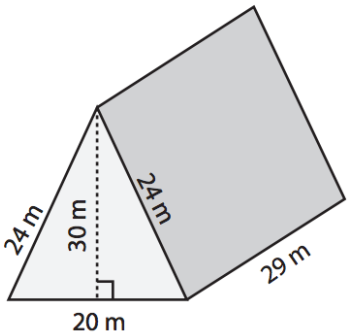

Figure Name:

Find the surface area and volume of the figure below. Show your work step by step. You may use a calculator.

2)

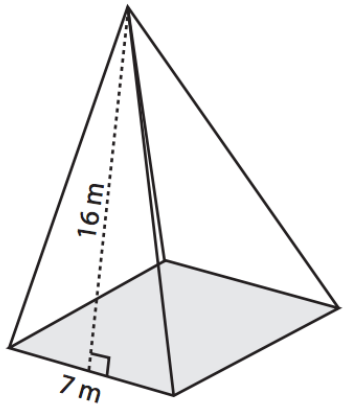

Figure Name:

Find only the surface area of the figure below. Show your work step by step. You may use a calculator.