Blooming Integers

Addition of integers and patterns

Name _____

{$^{-}3$, $^{-}2$, $^{-}1$, 0, 1, 2, 3, 4, 5}

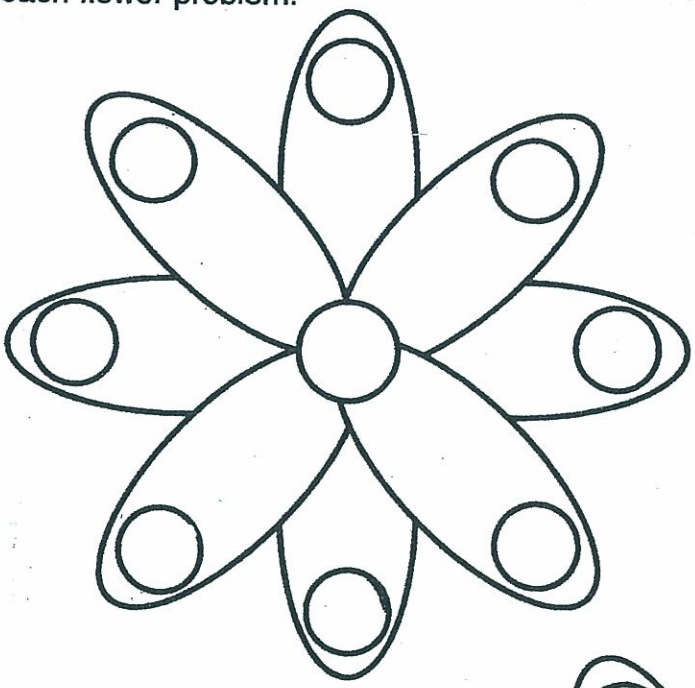

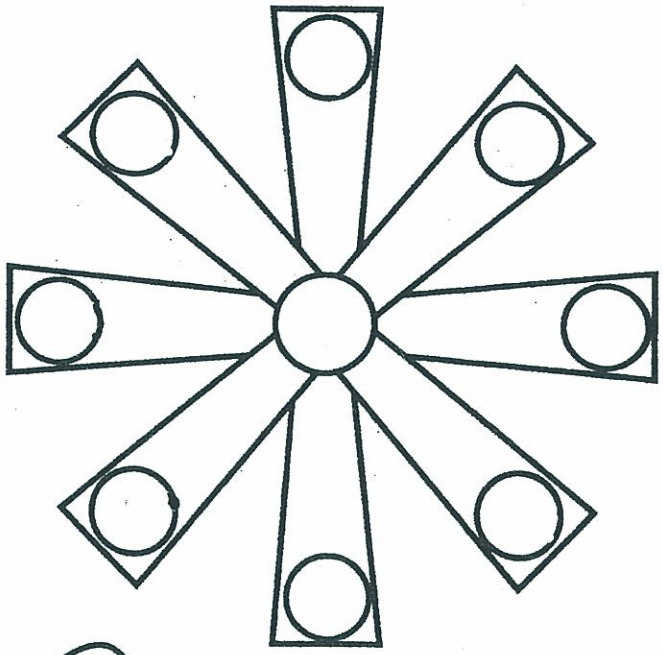

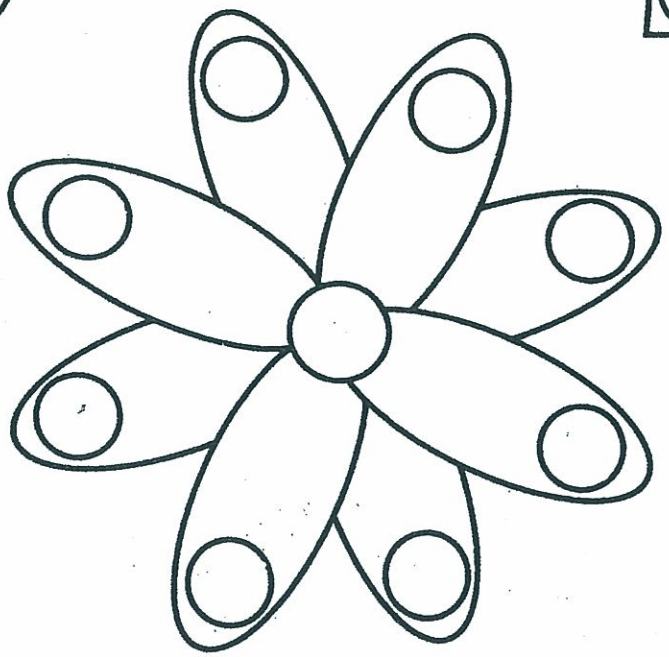

Use the set of integers above in each flower below to make each line of petals equal the same sum. (Note: Each flower will have a different sum.) Explain the pattern which helped you solve each flower problem.

Explanation: _____

_____

_____

© Frank Schaffer Publications, Inc.